Surname	Centre Number	Candidate Number
First name(s)		0

GCSE

C300UB0-1

A19-C300UB0-1

THURSDAY, 7 NOVEMBER 2019 – MORNING

MATHEMATICS – Component 2

Calculator-Allowed Mathematics

HIGHER TIER

2 hours 15 minutes

ADDITIONAL MATERIALS

A calculator will be required for this examination.

A ruler, protractor and a pair of compasses may be required.

INSTRUCTIONS TO CANDIDATES

Use black ink or black ball-point pen.

You may use a pencil for graphs and diagrams only.

Write your name, centre number and candidate number in the spaces at the top of this page.

Answer **all** the questions in the spaces provided.

If you run out of space, use the continuation page(s) at the back of the booklet, taking care to number the question(s) correctly.

Take π as 3·142 or use the π button on your calculator.

INFORMATION FOR CANDIDATES

You should give details of your method of solution when appropriate.

Unless stated, diagrams are not drawn to scale.

Scale drawing solutions will not be acceptable where you are asked to calculate.

The number of marks is given in brackets at the end of each question or part-question.

You are reminded of the need for good English and orderly, clear presentation in your answers.

For Examiner's use only		
Question	**Maximum Mark**	**Mark Awarded**
1.	3	
2.	3	
3.	4	
4.*(a)*	3	
4.*(b)(c)(d)*	6	
5.	8	
6.	7	
7.*(a)(b)*	7	
7.*(c)*	8	
8.	9	
9.	9	
10.	5	
11.	4	
12.	12	
13.	6	
14.	6	
15.	9	
16.	7	
17.	4	
Total	**120**	

C300UB01 01

© WJEC CBAC Ltd.

Formula list

Area and volume formulae

Where r is the radius of the sphere or cone, l is the slant height of a cone and h is the perpendicular height of a cone:

Curved surface area of a cone = πrl

Surface area of a sphere = $4\pi r^2$

Volume of a sphere = $\frac{4}{3}\pi r^3$

Volume of a cone = $\frac{1}{3}\pi r^2 h$

Kinematics formulae

Where a is constant acceleration, u is initial velocity, v is final velocity, s is displacement from the position when $t = 0$ and t is time taken:

$$v = u + at$$

$$s = ut + \frac{1}{2}at^2$$

$$v^2 = u^2 + 2as$$

Examiner only

1. 25 years ago, Raveena's grandparents invested £500 for her in an account paying 3·4% compound interest per annum.
No extra money was paid in and no money was withdrawn during these 25 years.

Raveena has decided to withdraw all the money in the account after 25 years.

How much should Raveena receive?
Give your answer correct to the nearest penny.
You must show all your working. [3]

.....

.....

.....

.....

.....

.....

.....

.....

.....

.....

C300UB01 03

Examiner only

2.

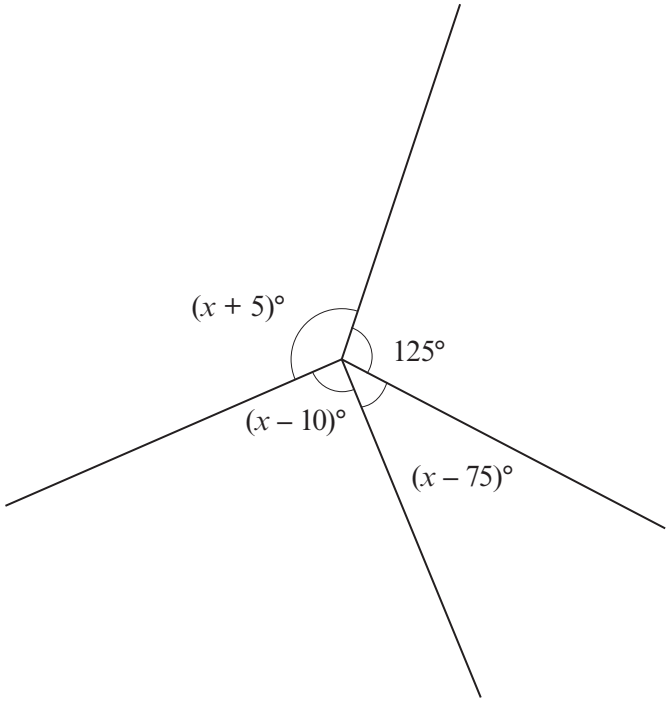

Diagram not drawn to scale

Write an equation in terms of x and solve it.
You must show all your working. [3]

.....

.....

.....

.....

.....

.....

.....

.....

.....

x = ...

Examiner only

3. The table below gives information from the Highway Code on stopping distances for cars.

Speed	**Stopping distance in metres = Thinking distance + Braking distance** (Thinking distance is given first, followed by Braking distance)
20 mph	6 m | 6 m
30 mph	9 m | 14 m
40 mph	12 m | 24 m
50 mph	15 m | 38 m

Remember 50 mph is 80 km/h.

The stopping distances given in the Highway Code assume good driving conditions and alert drivers.

When a driver is tired and the road is wet, the thinking distance increases by 30% and the braking distance increases by 20%.

A tired driver travels at 64 km/h in wet driving conditions.

Calculate their stopping distance in metres. [4]

.....

.....

.....

.....

.....

.....

.....

.....

.....

.....

C300UB01 05

Examiner only

4. *(a)* Expand and simplify $(2x - 7)(3x - 8)$. [3]

.....

.....

.....

(b) Solve $w^2 + 8w - 33 = 0$. [3]

.....

.....

.....

.....

.....

(c) Factorise $b^2 - 144$. [1]

.....

.....

(d) Rearrange the following to make e the subject.
Simplify your answer.

$$9e^2 = t^4$$ [2]

.....

.....

.....

.....

.....

.....

Examiner only

5. *(a)* In Queenbridge, the mean daily snowfall for a week was 1·6 cm.
If there had been 1 cm more snowfall on each day, what would the mean daily snowfall have been? [1]

.....

.....

(b) In Sansburg, the snowfall for each of the first 10 days in January was measured.
The results are summarised in the table below.

Daily snowfall, s in cm	Number of days
$1{\cdot}5 \leqslant s < 2{\cdot}5$	4
$2{\cdot}5 \leqslant s < 3{\cdot}5$	2
$3{\cdot}5 \leqslant s < 4{\cdot}5$	1
$4{\cdot}5 \leqslant s < 5{\cdot}5$	0
$5{\cdot}5 \leqslant s < 6{\cdot}5$	3

Calculate an estimate for the mean daily snowfall for these 10 days. [4]

.....

.....

.....

.....

.....

.....

.....

.....

C300UB01 07

(c) During the first 5 days of February, the mean snowfall in Awezell was 4·7 cm.
On 6th February the snowfall was 23·9 cm.

Calculate the mean snowfall for the first 6 days of February. [3]

.....

.....

.....

.....

.....

..... cm

Examiner only

6.

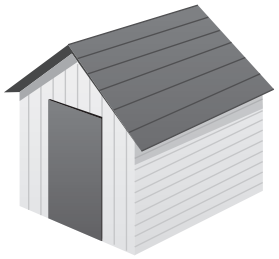

(a) Shireen has a new shed.

The walls of the shed are vertical.
The shed stands on horizontal ground.
The uniform cross-section has one line of symmetry.

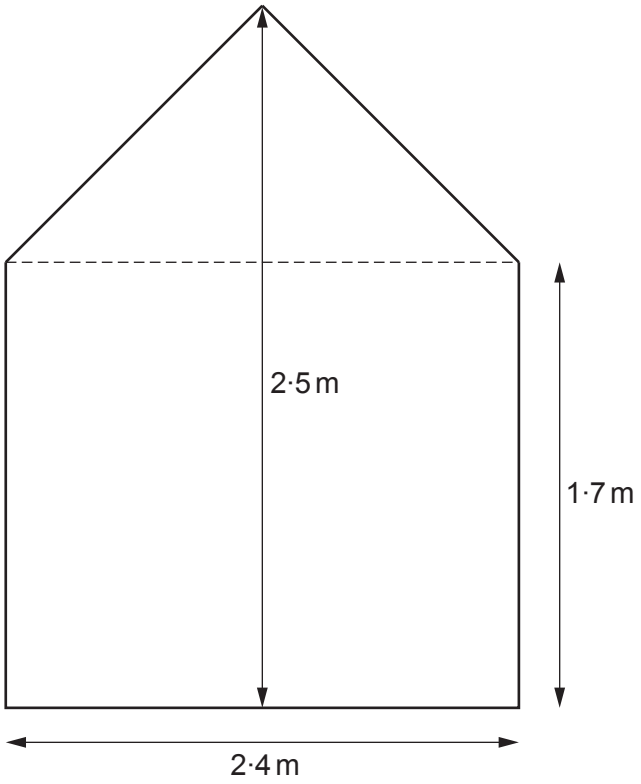

Diagram not drawn to scale

The diagram below shows some of the measurements of the cross-section.

Calculate the size of the angle between the roof of the shed and the horizontal. [4]

.....

.....

.....

.....

.....

.....

.....

.....

Examiner only

(b)

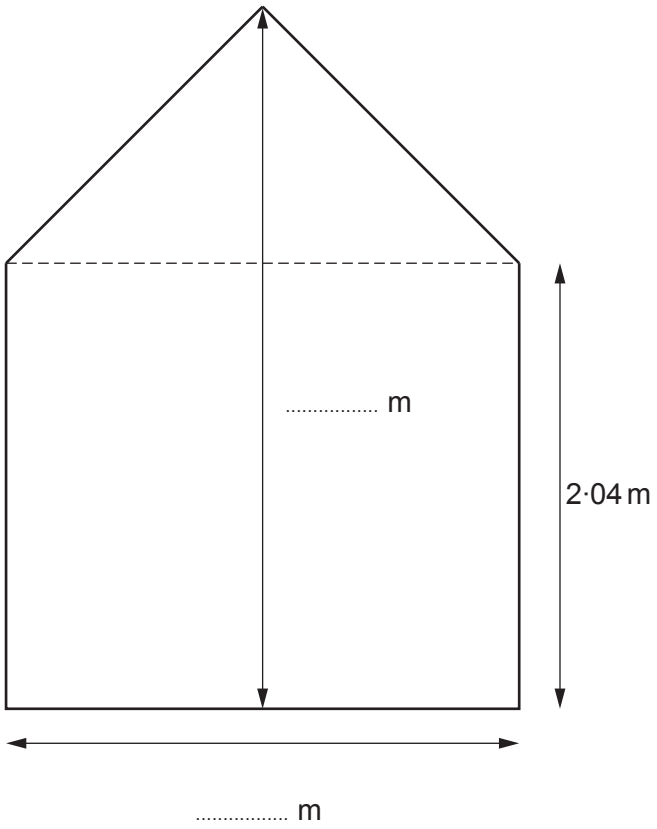

Diagram not drawn to scale

Petra has a mathematically similar shed.

Calculate the two missing measurements on the diagram above.
You must show all your working. [3]

.....

.....

.....

.....

.....

.....

.....

.....

C300UB01
09

Examiner only

7. *(a)*

Recipe for scones	
Ratio of ingredients flour : butter : sugar 70 : 17 : 10	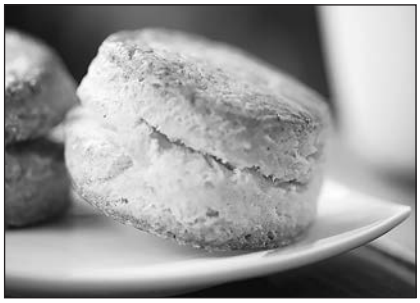

Nadeen has 102 g of butter and plenty of flour and sugar.
Nadeen uses all this butter to make scones.

Calculate the quantity of flour and sugar Nadeen needs. [3]

.....

.....

.....

.....

Flour ..... g

Sugar ..... g

(b)

Nutrition per scone				
kcal	fat	carbohydrates	fibre	protein
268	10 g	41 g	1 g	6 g

Nadeen has been recommended to eat 2200 kcal per day.
She eats two scones for lunch.
Her breakfast was 390 kcals.

What percentage of the recommended daily kcals does Nadeen have **left** for meals later in the day?
Give your answer correct to the nearest 0.01%. [4]

.....

.....

.....

.....

.....

Examiner only

(c)

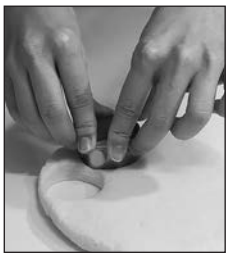

Nadeen used a cutter to make her scones.
The cutter has a circular cross-section, with a diameter of 5 cm.
The depth of the scone mixture cut was 0·8 cm.

(i) Calculate the area of the top face of a scone. [3]

.....

.....

.....

.....

.....

(ii) Calculate the total surface area of a scone.
State any assumption you make.

Assumption: [5]

.....

.....

.....

.....

.....

.....

.....

.....

.....

.....

.....

.....

Total surface area ..... cm^2

C300UB01
11

Examiner only

8. *(a)* In 2015, the average price of coal sold by a mine in the USA was \$31.83 per ton.
This coal was then delivered to power stations.
The power stations paid \$42.58 per ton for this coal.
The difference in price was the delivery cost.

What percentage of the original price of the coal was this delivery cost?
Give your answer correct to 3 significant figures. [3]

.....

.....

.....

.....

.....

.....

.....

(b) In the USA and the UK the word 'ton' means different amounts:

- a UK ton = 1016 kg,
- a USA ton = 907 kg,
- a tonne (called a metric ton in the USA) = 1000 kg.

What is the difference between a UK ton and a USA ton?
Give your answer in tonnes. [2]

.....

.....

.....

.....

.....

.....

Examiner only

(c)

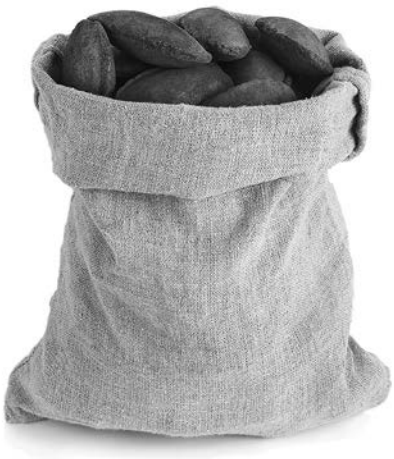

A preformed piece of coal weighs 100 g **correct to the nearest 5 g**.
A bag contains 30 pieces of preformed coal.

Complete the sticker to attach to this bag of coal. [4]

This bag of coal weighs **at least**

..... **kg**

.....

.....

.....

.....

C300UB01 13

Examiner only

9. A square lawn has a side of length 8 m.
A builder is asked to make a path around the outside edge of the square lawn.

(a) The plan was for a path of width y metres with all the edges of the path being straight.

Find an expression for the area of this path in terms of y.
Give your answer in its simplest form. [4]

.....

.....

.....

.....

.....

.....

.....

.....

.....

Examiner only

(b) Before the builder started, the plan was updated and the following agreed:

- at each corner of the lawn the path should be a quarter circle,
- the width of the path is to be 1·5 m,
- the path is to be made of 8 cm thick concrete.

Calculate the volume of the concrete needed for the path. [5]

Examiner only

10.

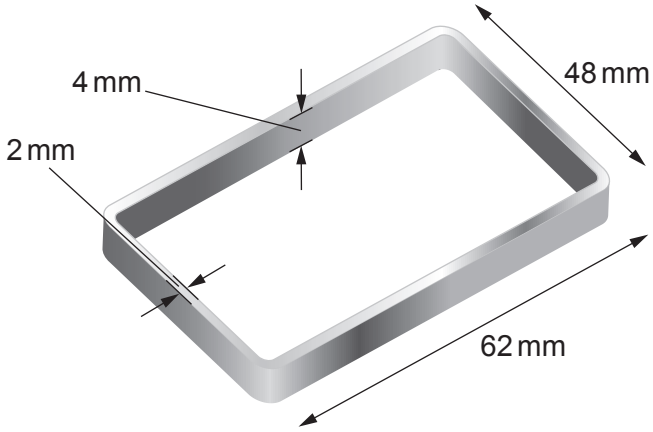

Diagram not drawn to scale

Candice has been given a bracelet.

The dimensions of the bracelet are given below.

Candice knows it is made entirely from one metal. She is not sure if it is copper, silver or gold. Her bracelet has a mass of approximately 18 g.

Metal	Density (g/cm^3)
Copper	8·96
Silver	10·49
Gold	19·32

Convince Candice that her bracelet is made from silver.
You must show all your working. [5]

.....

.....

.....

.....

.....

.....

.....

.....

.....

.....

.....

Examiner only

11.

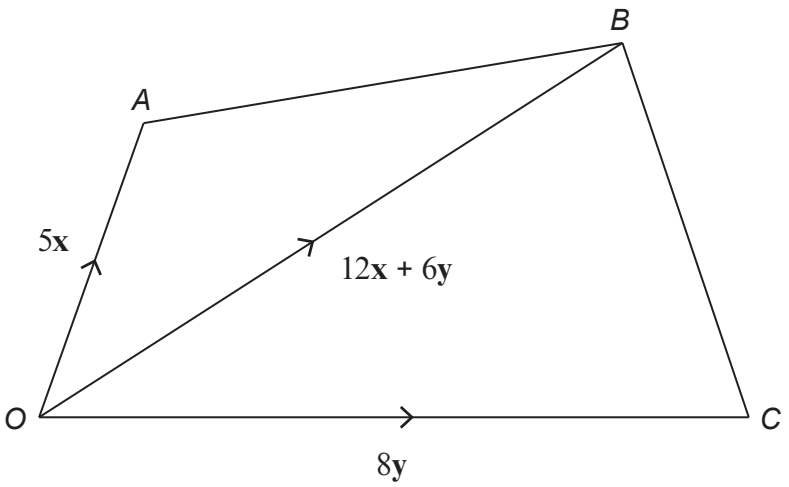

Diagram not drawn to scale

The diagram shows quadrilateral *OABC*.
OA = $5\mathbf{x}$, **OB** = $12\mathbf{x} + 6\mathbf{y}$ and **OC** = $8\mathbf{y}$.

(a) Express **CA** in terms of $\mathbf{x}$ and $\mathbf{y}$. [1]

.....

(b) *P* is the midpoint of *OB*.
Express each of the following in terms of $\mathbf{x}$ and $\mathbf{y}$.
Give each of your answers in the simplest form.

(i) **OP** [1]

.....

.....

(ii) **PA** [1]

.....

.....

(c) Does *P* lie on *CA*?

Yes ☐ No ☐

You must give a reason for your answer. [1]

.....

.....

.....

Examiner only

12. *(a)* Factorise and hence solve the following equation. [3]

$$4x^2 + 16x + 15 = 0$$

.....

.....

.....

.....

(b) Find the nth term of the following sequence. [2]

7, 10, 15, 22, 31, 42, ...

.....

.....

.....

.....

(c) Ali walks slowly from home through a forest and back home again.

He walks a total distance of $(3x + 1)$ km in a time of $(\frac{x}{2} + 6)$ hours.
Ali's average speed is 2 km/h.
He left home at 9 a.m.

At what time did Ali return home? [4]

.....

.....

.....

.....

.....

.....

.....

.....

.....

Ali returned home at .....

Examiner only

(d) The expression $x^2 + 18x + 2$ has a minimum value.
By **completing the square**, complete the statements below.
You must show all your working. [3]

'The minimum value of $x^2 + 18x + 2$ occurs when x = ...'

'The minimum value of $x^2 + 18x + 2$ is .....'

.....

.....

.....

.....

13. Solve the following simultaneous equations.

$$y = 3x^2 + 4x - 7$$
$$y = 2x + 5$$

Use an algebraic method and give your answers correct to 2 decimal places. [6]

.....

.....

.....

.....

.....

.....

.....

.....

.....

.....

.....

.....

.....

.....

Examiner only

14.

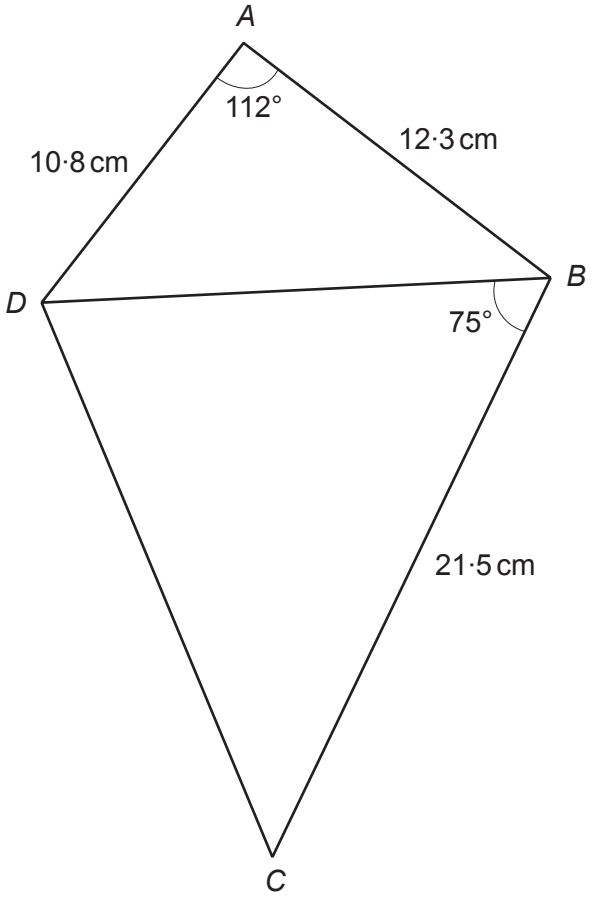

Diagram not drawn to scale

Calculate the area of *ABCD*. [6]

.....

.....

.....

.....

.....

.....

.....

.....

.....

.....

.....

Examiner only

Examiner only

15.

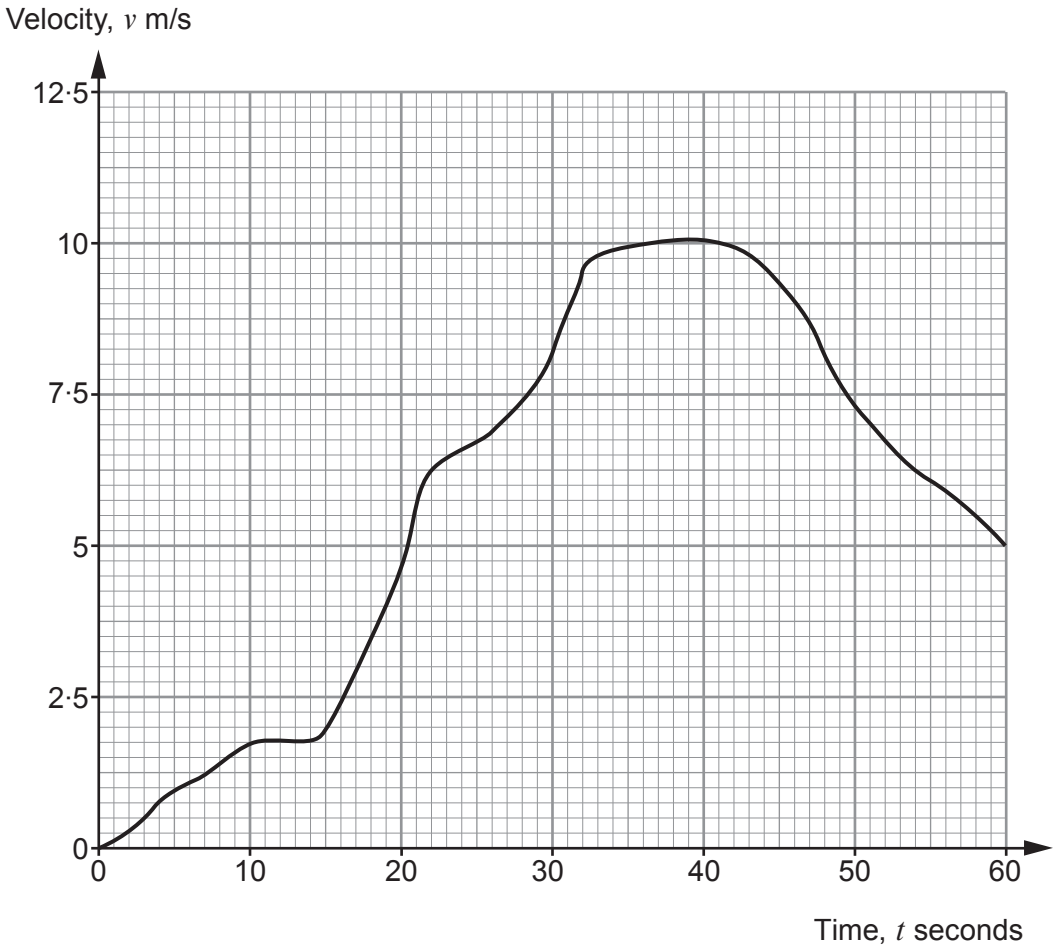

The velocity-time graph below shows the first 60 seconds of a car's journey.

(a) After how many seconds was the velocity of the car 9 **km/h**? [4]

.....

.....

.....

.....

.....

After ..... seconds

Examiner only

(b) Harriet argues that the acceleration at $t = 22$ represents the typical acceleration of the car during the first 32 seconds of this period.

Explain why Harriet's argument is correct. [1]

.....

.....

.....

.....

(c) Over the same 60 seconds, the velocity, v m/s, at time, t seconds, of another car is given by the following equation.

$$v = 7 + \frac{t^2}{1000}$$

Find two times for which the difference in the two cars' velocities was 2·5 m/s.
Give these times correct to the nearest second.
You must show all your working. [4]

.....

.....

.....

.....

.....

.....

.....

.....

.....

Examiner only

16. *(a)* The volume of a cone is equal to the volume of a sphere.
The radius of the cone is four times the radius of the sphere.

Show that the perpendicular height of the cone is a quarter of the radius of the sphere. [4]

(b) The radii of two spheres are in the ratio 2 : 7.
The volume of the smaller sphere is $10{\cdot}4\,\text{cm}^3$.

Calculate the volume of the larger sphere. [3]

Examiner only

17.

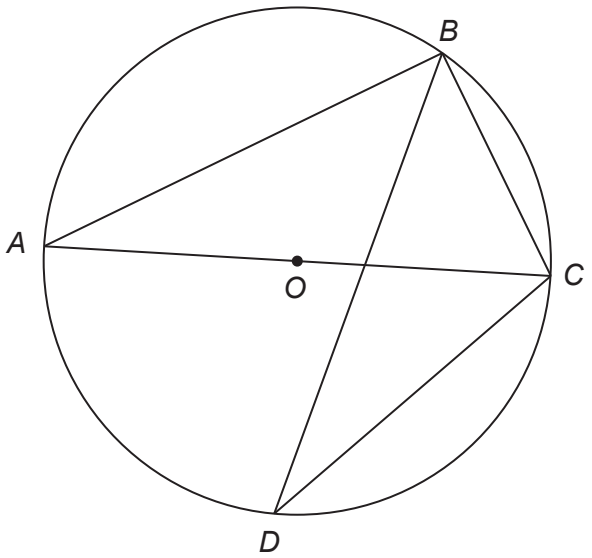

Diagram not drawn to scale

The diagram shows a circle with centre O.
Points A, B, C and D all lie on the circumference of the circle.

The radius of the circle is 3·6 cm, BC = 4·1 cm and $B\hat{C}D$ = 93°.

Prove that $D\hat{B}C$ = 52·3°, correct to 3 significant figures.
You must show all your working and give a reason for each stage of your proof. [4]

.....

.....

.....

.....

.....

.....

.....

.....

.....

.....

.....

.....

.....

END OF PAPER

Examiner only

For continuation only.

Examiner only

For continuation only.